www.PapaCambridge.com

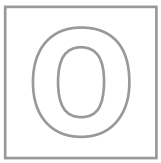

UNIVERSITY OF CAMBRIDGE INTERNATIONAL EXAMINATIONS
General Certificate of Education Ordinary Level

GEOGRAPHY **2217/01**

Paper 1 **October/November 2007**

INSERT

1 hour 45 minutes

READ THESE INSTRUCTIONS FIRST

This Insert contains Photographs A and B for Question 1, Figs 3A, 3B and 3C for Question 2 and Fig. 8 for Question 5.

This document consists of **6** printed pages and **2** blank pages.

SP (NF/KN) T45024
© UCLES 2007

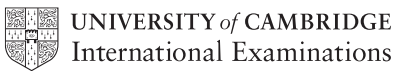

www.PapaCambridge.com

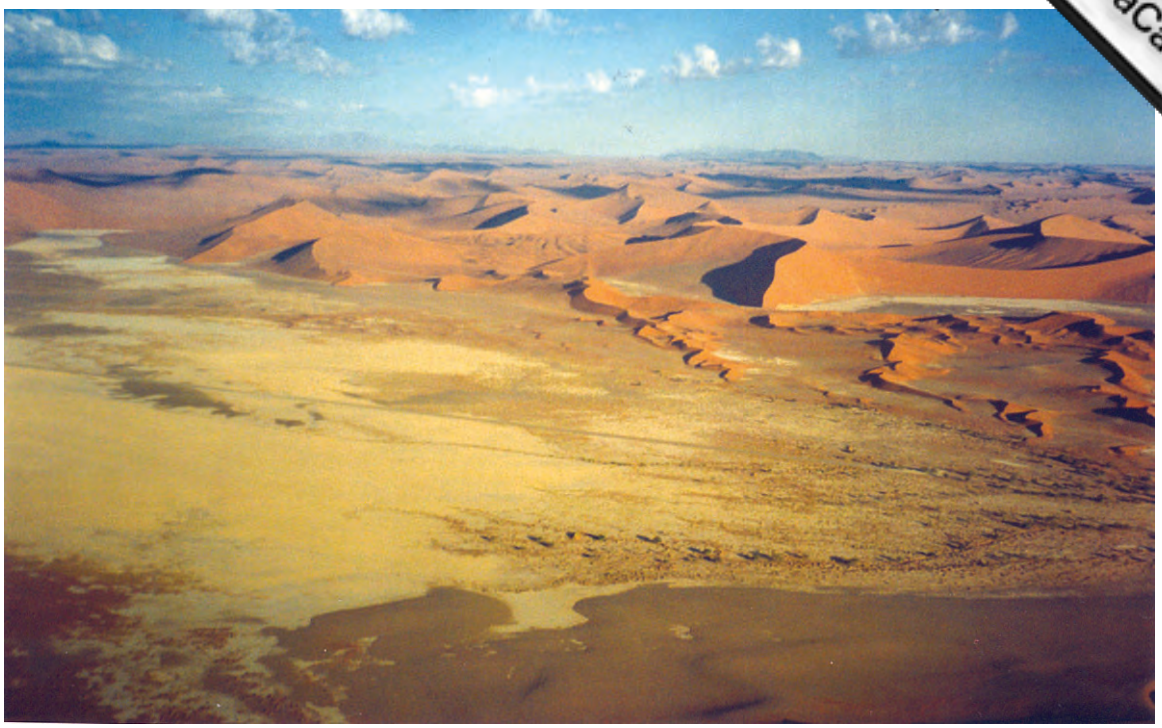

Photograph A for Question 1(b)

www.PapaCambridge.com

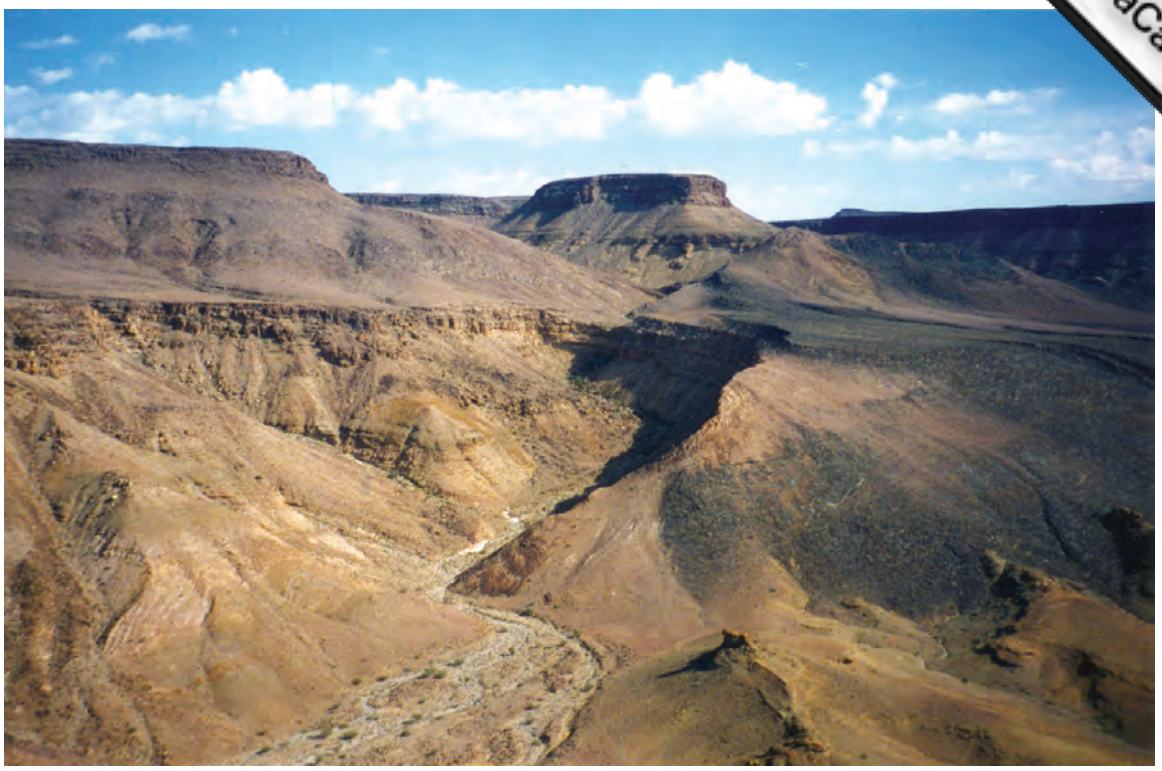

Photograph B for Question 1(b)

www.PapaCambridge.com

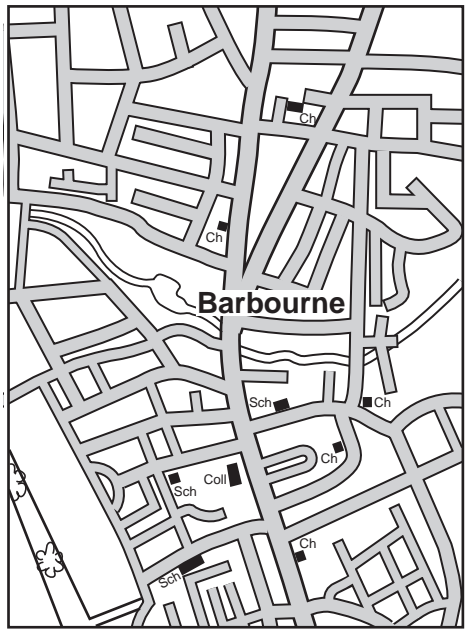

Barbourne

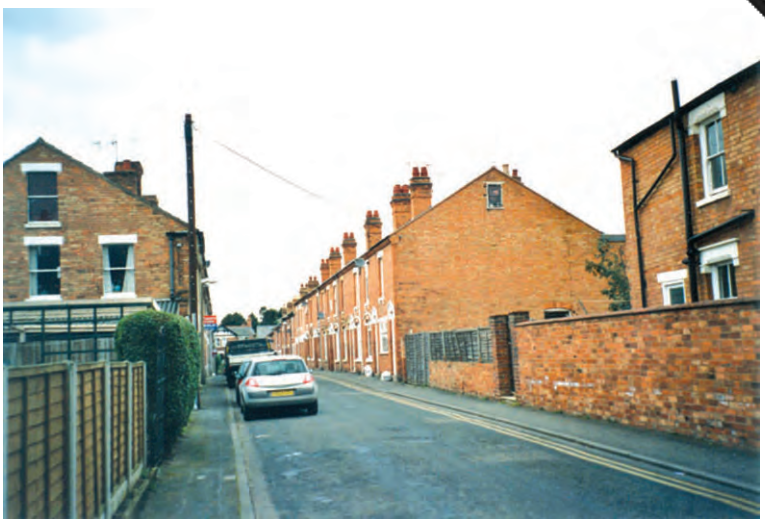

Key

Ch	Church
Coll	College
Sch	School

Fig. 3A for Question 2(b)

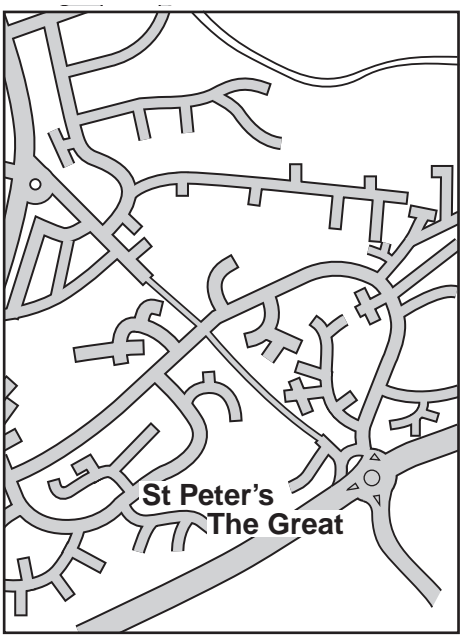

St Peter's

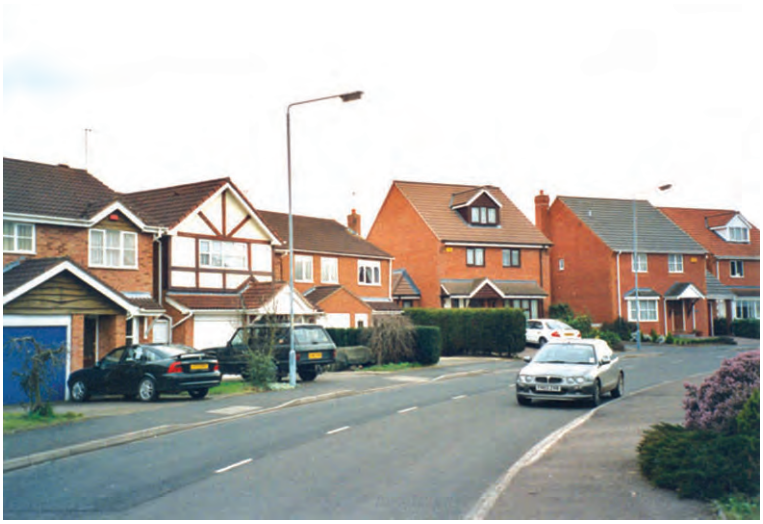

Fig. 3B for Question 2(b)

www.PapaCambridge.com

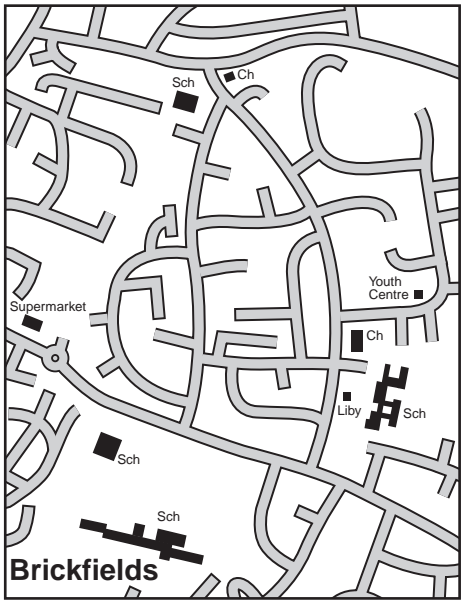

Brickfields

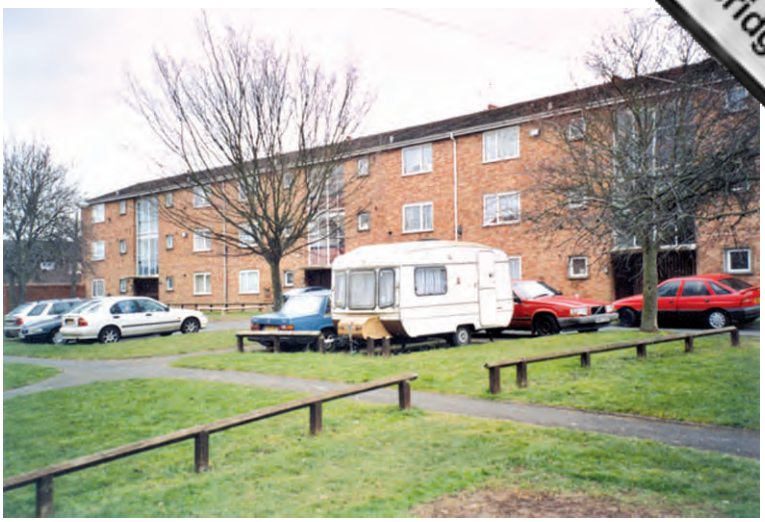

Key	Ch	Church
	Liby	Library
	Sch	School

Fig. 3C for Question 2(b)

www.PapaCambridge.com

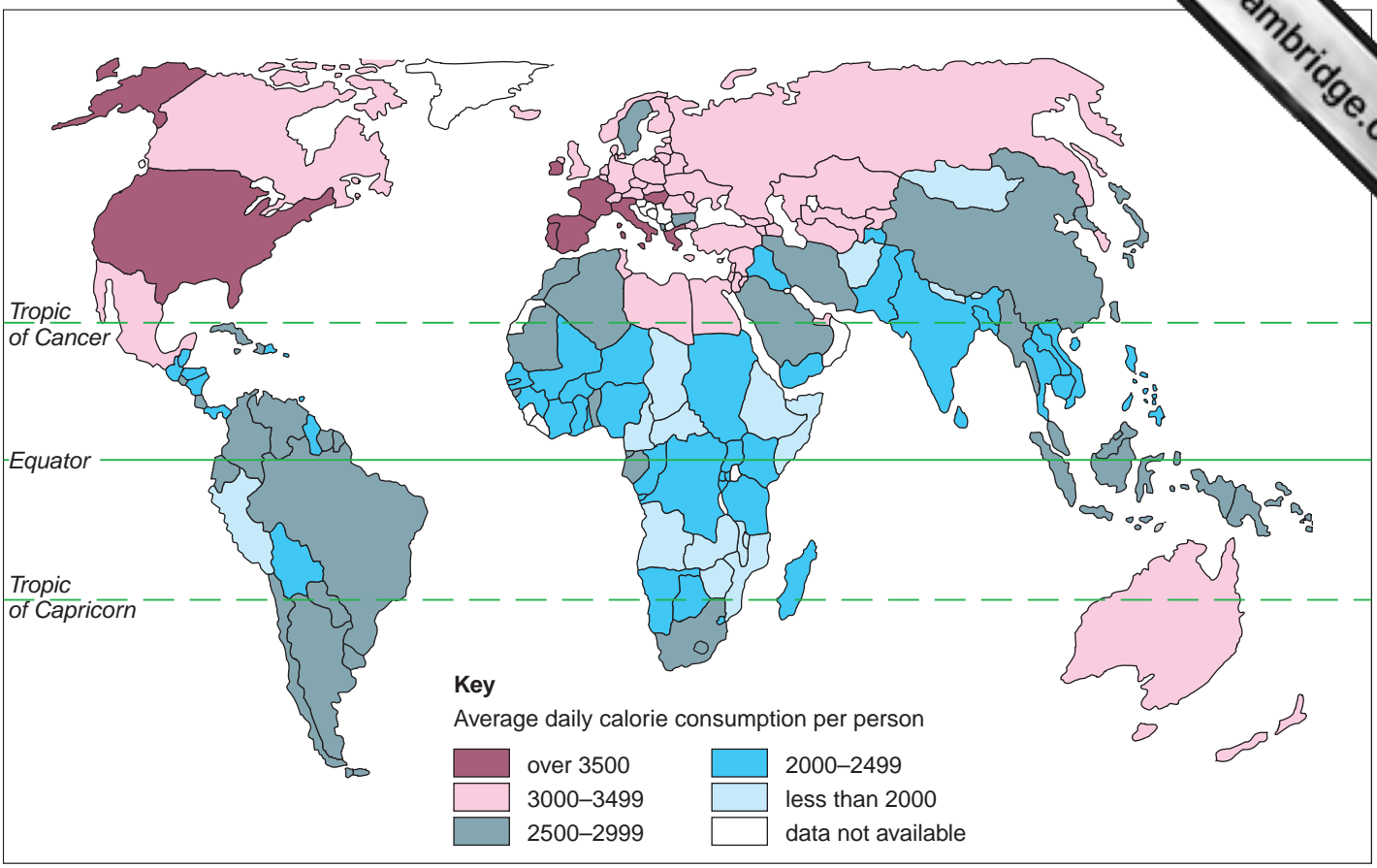

Fig. 8 for Question 5

BLANK PAGE

www.PapaCambridge.com

BLANK PAGE

www.PapaCambridge.com

University of Cambridge International Examinations is part of the Cambridge Assessment Group. Cambridge Assessment is the brand name of University of